International Time Zones

Los Angeles (-8)

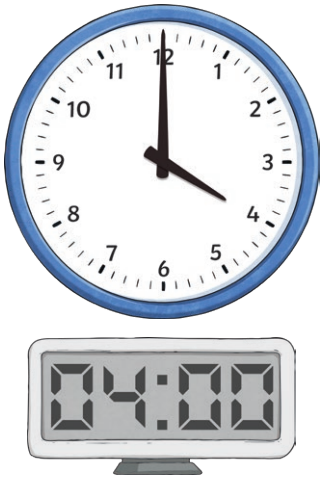

Calgary (-7)

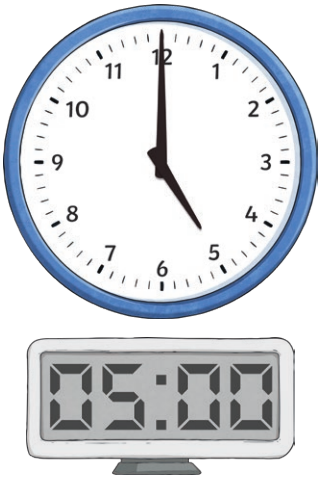

New York (-5)

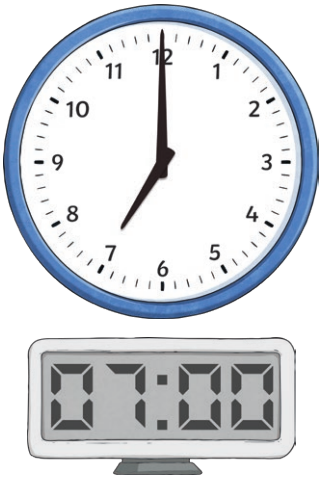

Brasília (-4)

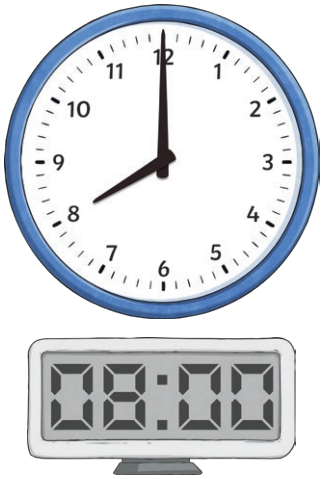

Dublin (+ - 0)

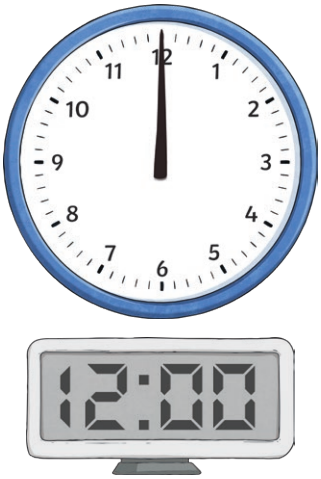

Paris (+1)

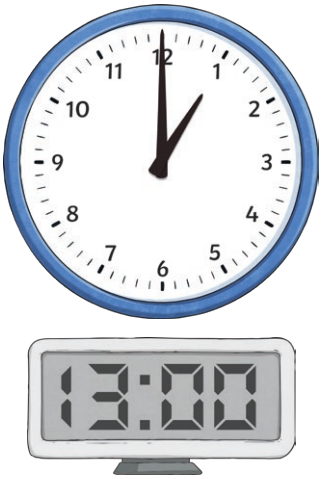

Moscow (+3)

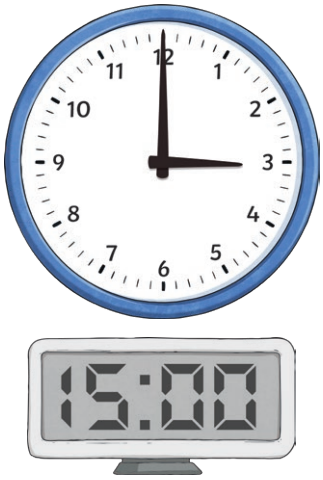

Beijing (+7)

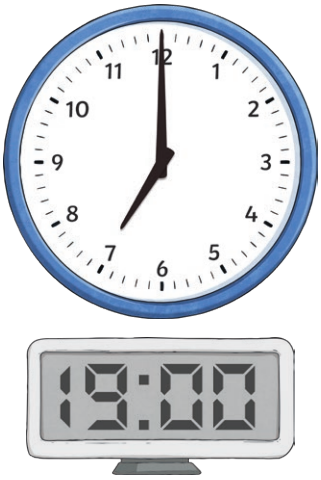

Sydney (+11)

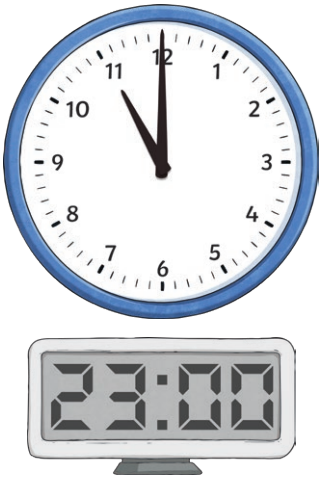

Complete the sentences.

1. Dublin is _____ hours _____ of New York.
2. Dublin is _____ hour _____ Paris.
3. Paris is _____ hours _____ of Brasília.
4. Sydney is _____ hours _____ of Los Angeles.
5. Calgary is _____ hours _____ Dublin.
6. _____ is 7 hours behind Moscow.
7. Paris is 6 hours behind _____.
8. _____ is 3 hours ahead of Dublin.

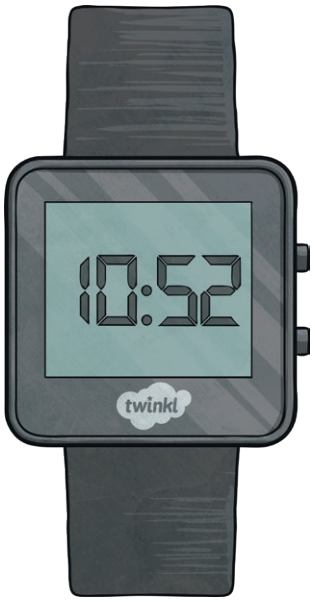

Figure out the correct time for each country.
Complete the table below. Use the clocks above to help you.

Los Angeles	Calgary	New York	Brasília	Dublin	Paris	Moscow	Beijing	Sydney
				16:00				
		05:00						
							19:30	
			21:45					
03:21								

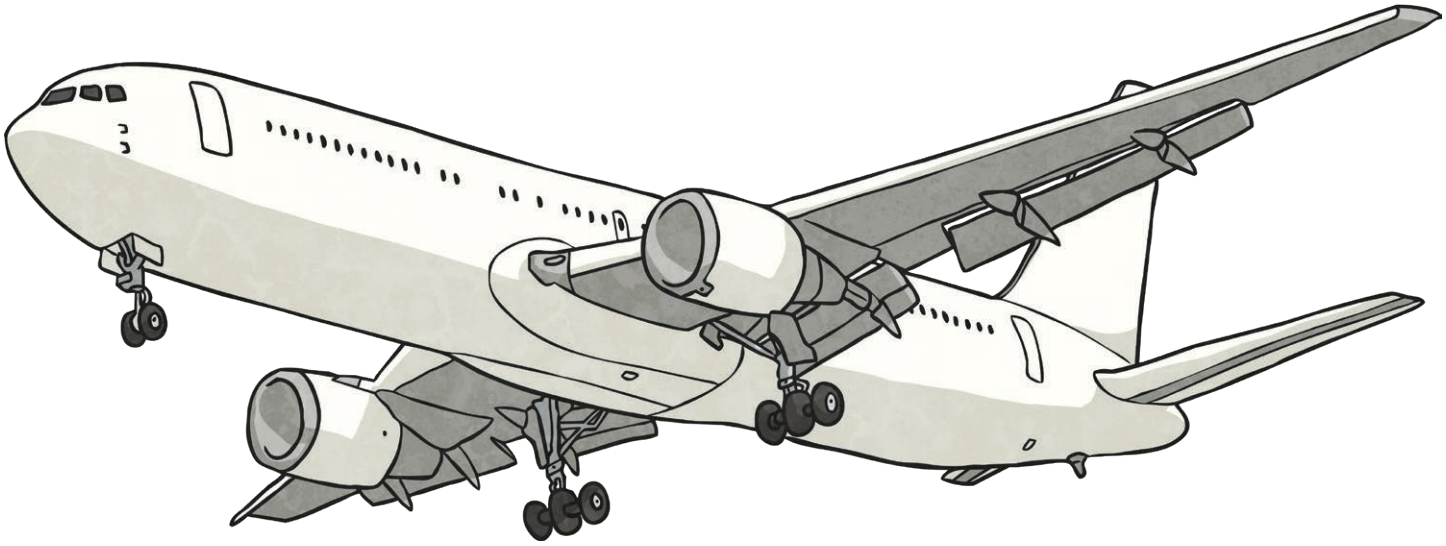

International Time Zones **Answers**

Complete the sentences.

1. Dublin is **5** hours **ahead** of New York.
2. Dublin is **1** hour **behind** Paris.
3. Paris is **5** hours **ahead** of Brasília.
4. Sydney is **19** hours **ahead** of Los Angeles.
5. Calgary is **7** hours **behind** Dublin.
6. **Brasília** is 7 hours behind Moscow.
7. Paris is 6 hours behind **Beijing**.
8. **Moscow** is 3 hours ahead of Dublin.

Figure out the correct time for each country.
Complete the table below. Use the clocks above to help you.

Los Angeles	Calgary	New York	Brasília	Dublin	Paris	Moscow	Beijing	Sydney
08:00	**09:00**	**11:00**	**12:00**	16:00	**17.00**	**19:00**	**23:00**	**03:00**
02:00	**03:00**	05:00	**06:00**	**10:00**	**11:00**	**13:00**	**17:00**	**21:00**
04:30	**05:30**	**07:30**	**08:30**	**12:30**	**13:30**	**15:30**	19:30	**23:30**
17:45	**18:45**	**20:45**	21:45	**01:45**	**02:45**	**04:45**	**08:45**	**12:45**
03:21	**04:21**	**06:21**	**07:21**	**11:21**	**12:21**	**14:21**	**18:21**	**22:21**